# Slope Fields and Euler's Method

10/31/2011

# Warm up

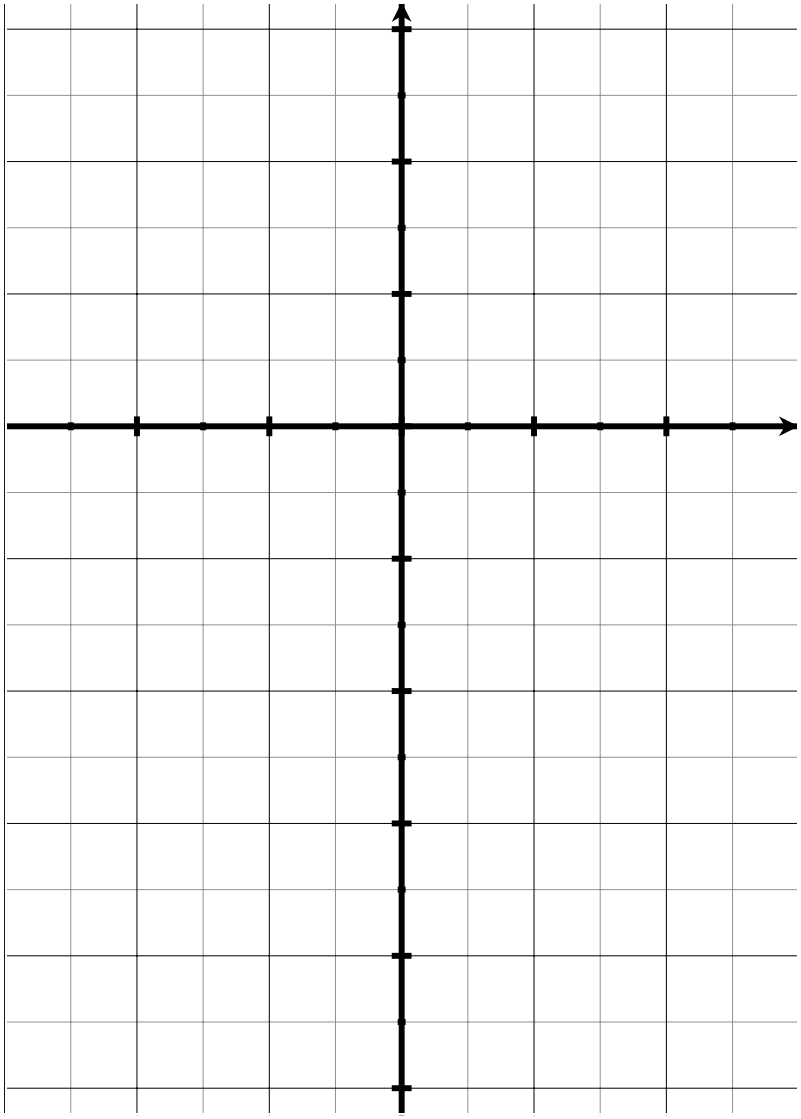

Suppose $\frac{dy}{dx} = y - x - 1$. Sketch part of the slope field for the following points:

| $x$ | $y$ | $\frac{dy}{dx}$ |
|---|---|---|
| -2 | 0 | |
| -2 | 1 | |
| -2 | -1 | |
| -1 | 1 | |
| -1 | -1 | |
| 0 | 2 | |
| 0 | 0 | |
| 0 | -2 | |
| 1 | -1 | |

# Warm up

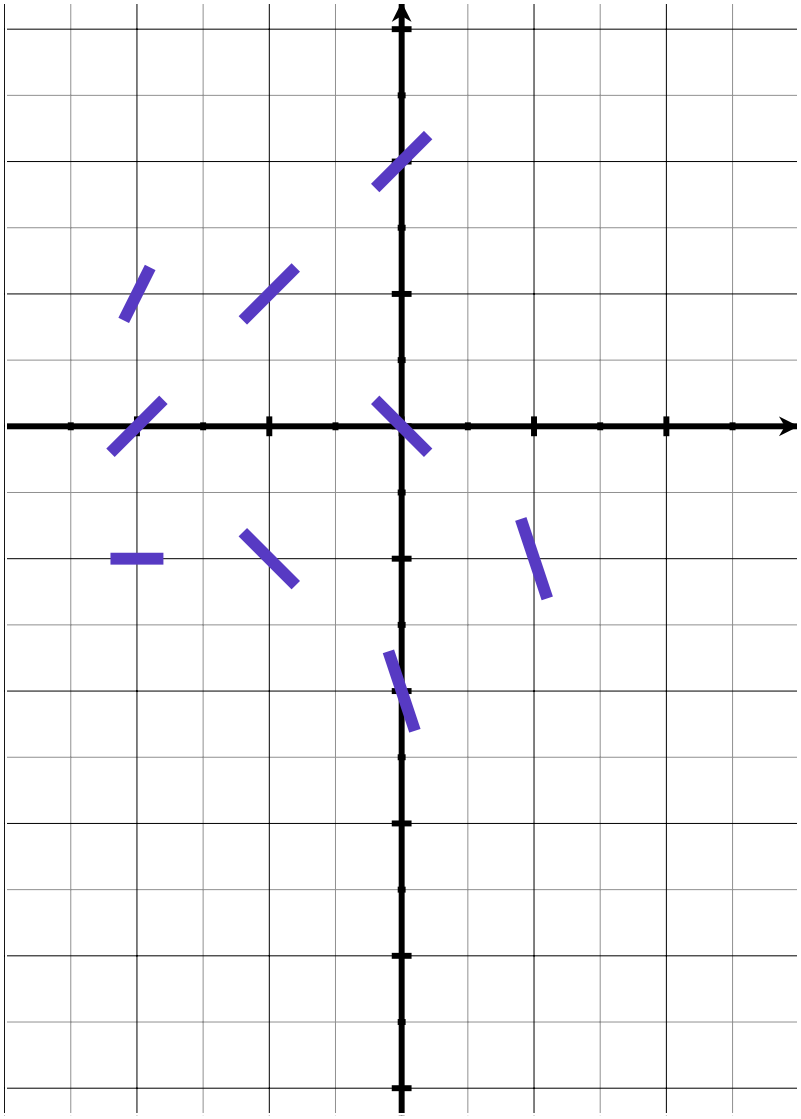

Suppose $\frac{dy}{dx} = y - x - 1$. Sketch part of the slope field for the following points:

| $x$ | $y$ | $\frac{dy}{dx}$ |
|---|---|---|
| -2 | 0 | 1 |
| -2 | 1 | 2 |
| -2 | -1 | 0 |
| -1 | 1 | 1 |
| -1 | -1 | -1 |
| 0 | 2 | 1 |
| 0 | 0 | -1 |
| 0 | -2 | -3 |
| 1 | -1 | -3 |

# Warm up

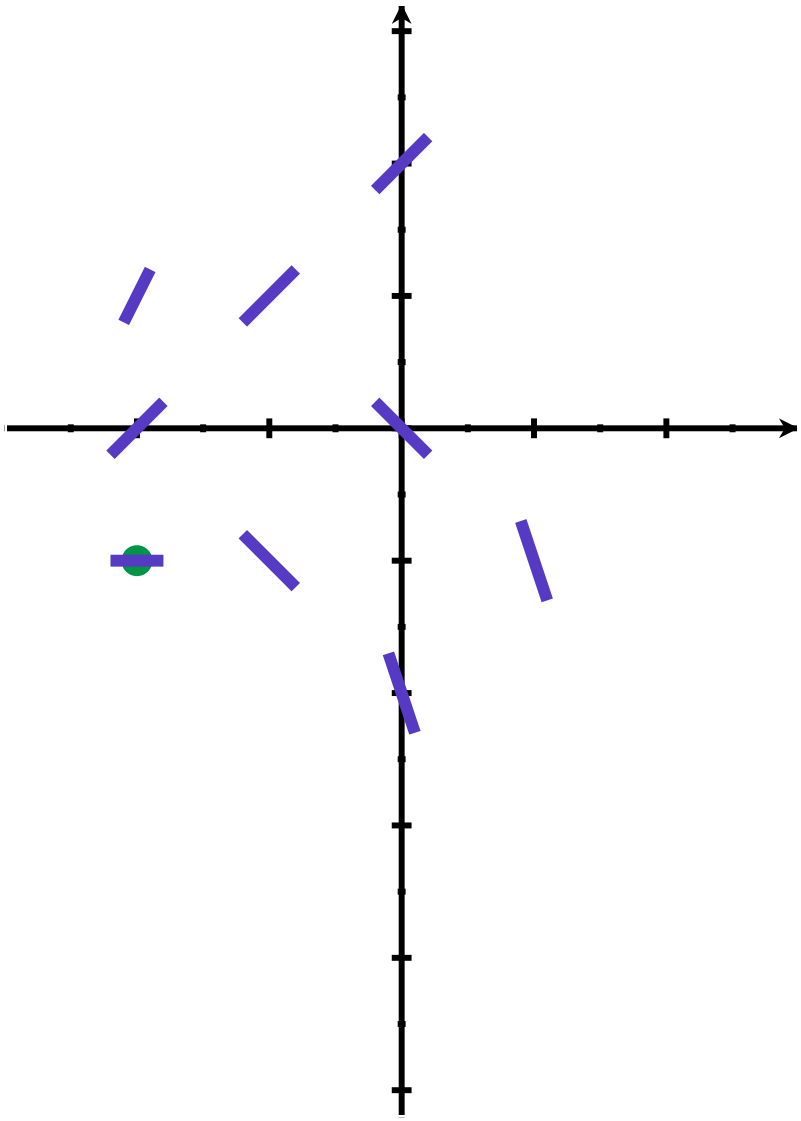

Suppose $\frac{dy}{dx} = y - x - 1$. Sketch part of the slope field for the following points:

| $x$ | $y$ | $\frac{dy}{dx}$ |
|---|---|---|
| -2 | 0 | 1 |
| -2 | 1 | 2 |
| -2 | -1 | 0 |
| -1 | 1 | 1 |
| -1 | -1 | -1 |
| 0 | 2 | 1 |
| 0 | 0 | -1 |
| 0 | -2 | -3 |
| 1 | -1 | -3 |

# Warm up

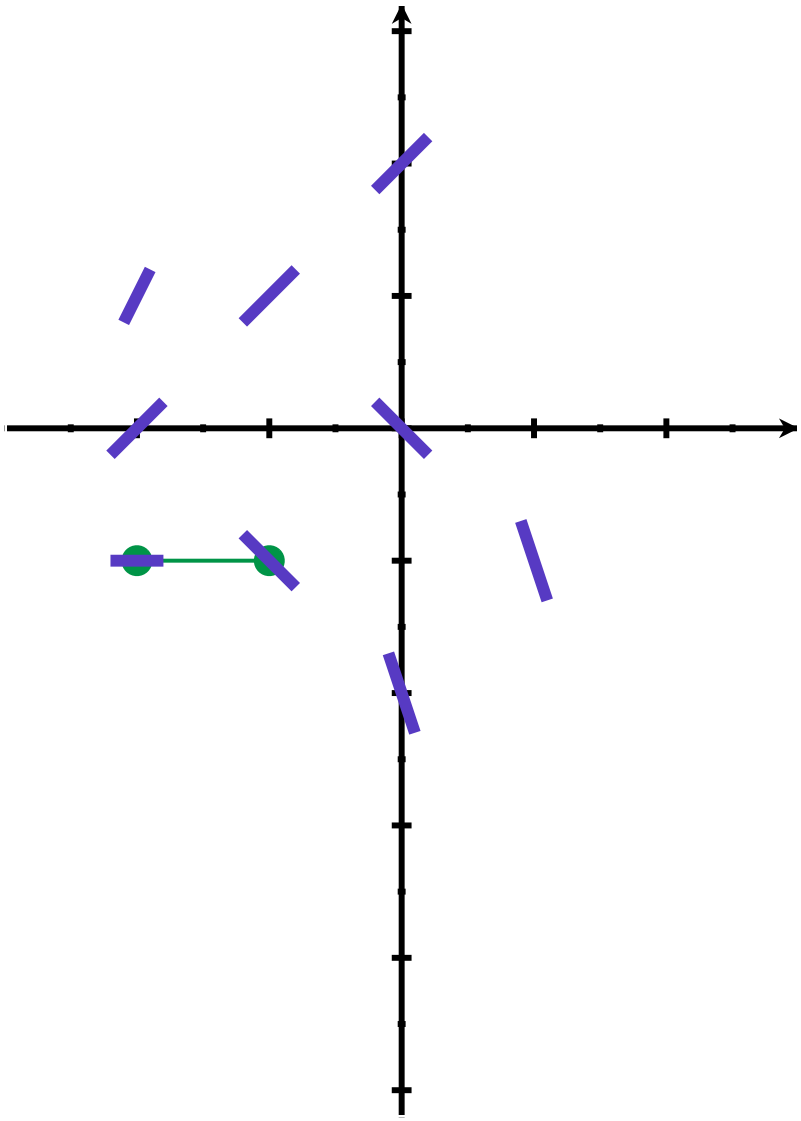

Suppose $\frac{dy}{dx} = y - x - 1$. Sketch part of the slope field for the following points:

| $x$ | $y$ | $\frac{dy}{dx}$ |
|---|---|---|
| -2 | 0 | 1 |
| -2 | 1 | 2 |
| -2 | -1 | 0 |
| -1 | 1 | 1 |
| -1 | -1 | -1 |
| 0 | 2 | 1 |
| 0 | 0 | -1 |
| 0 | -2 | -3 |
| 1 | -1 | -3 |

# Warm up

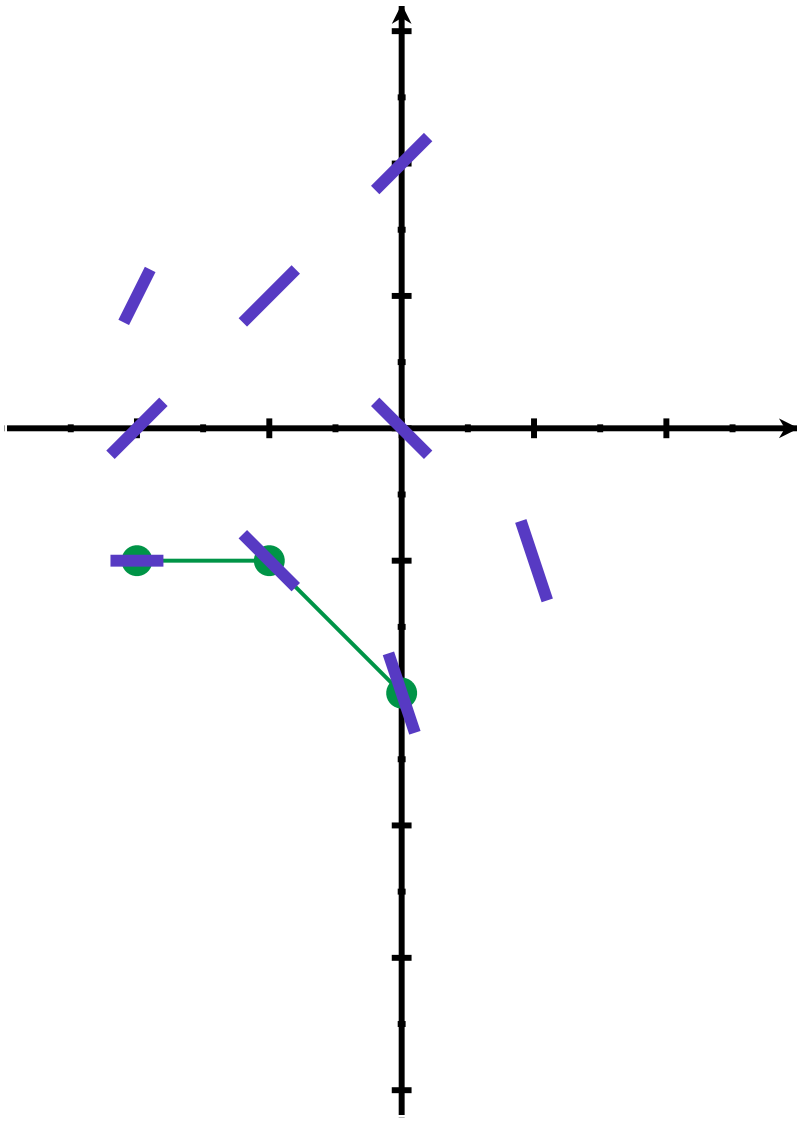

Suppose $\frac{dy}{dx} = y - x - 1$. Sketch part of the slope field for the following points:

| $x$ | $y$ | $\frac{dy}{dx}$ |
|---|---|---|
| -2 | 0 | 1 |
| -2 | 1 | 2 |
| -2 | -1 | 0 |
| -1 | 1 | 1 |
| -1 | -1 | -1 |
| 0 | 2 | 1 |
| 0 | 0 | -1 |
| 0 | -2 | -3 |
| 1 | -1 | -3 |

# Warm up

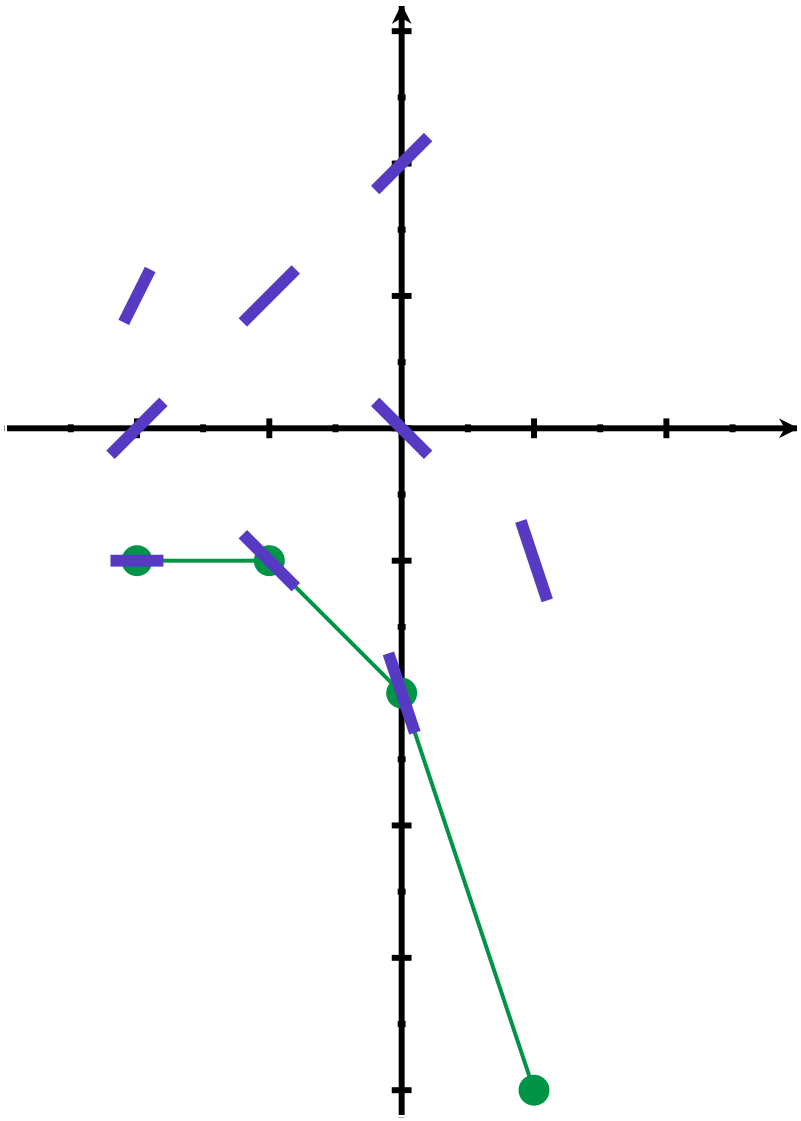

Suppose $\frac{dy}{dx} = y - x - 1$. Sketch part of the slope field for the following points:

| $x$ | $y$ | $\frac{dy}{dx}$ |
|---|---|---|
| -2 | 0 | 1 |
| -2 | 1 | 2 |
| -2 | -1 | 0 |
| -1 | 1 | 1 |
| -1 | -1 | -1 |
| 0 | 2 | 1 |
| 0 | 0 | -1 |
| 0 | -2 | -3 |
| 1 | -1 | -3 |

# Warm up

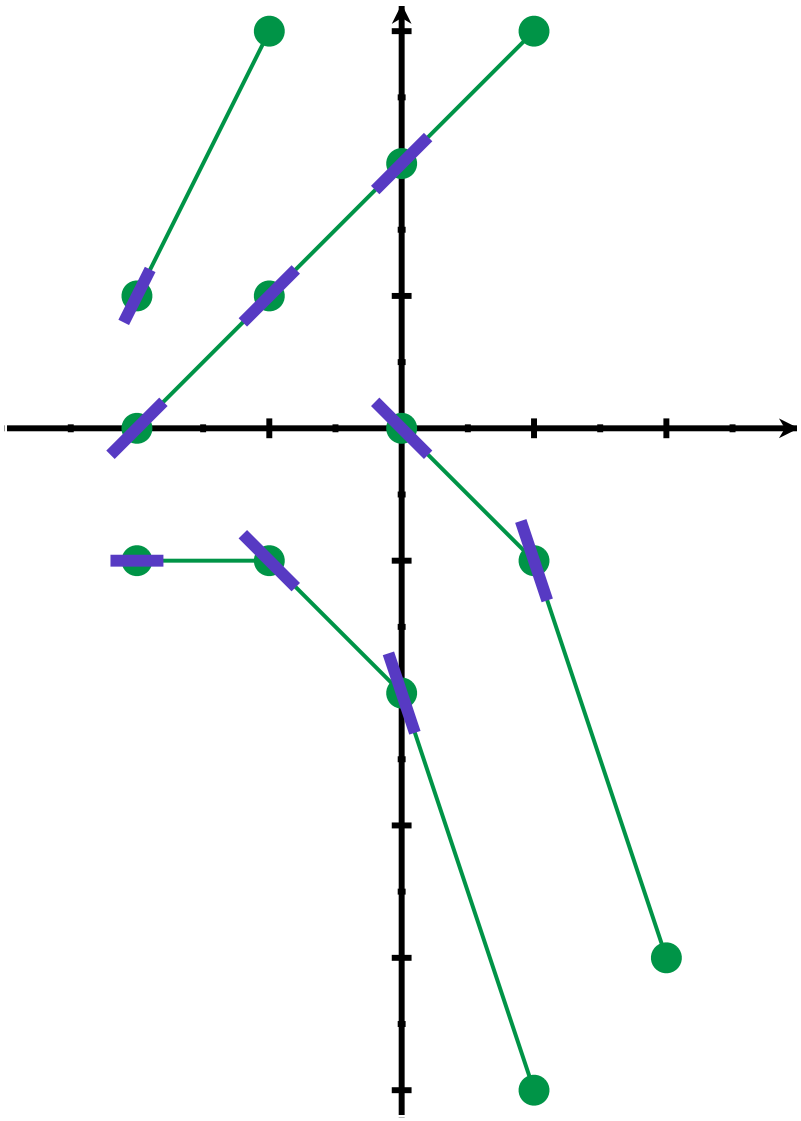

Suppose $\frac{dy}{dx} = y - x - 1$. Sketch part of the slope field for the following points:

| $x$ | $y$ | $\frac{dy}{dx}$ |
|---|---|---|
| -2 | 0 | 1 |
| -2 | 1 | 2 |
| -2 | -1 | 0 |
| -1 | 1 | 1 |
| -1 | -1 | -1 |
| 0 | 2 | 1 |
| 0 | 0 | -1 |
| 0 | -2 | -3 |
| 1 | -1 | -3 |

# Warm up

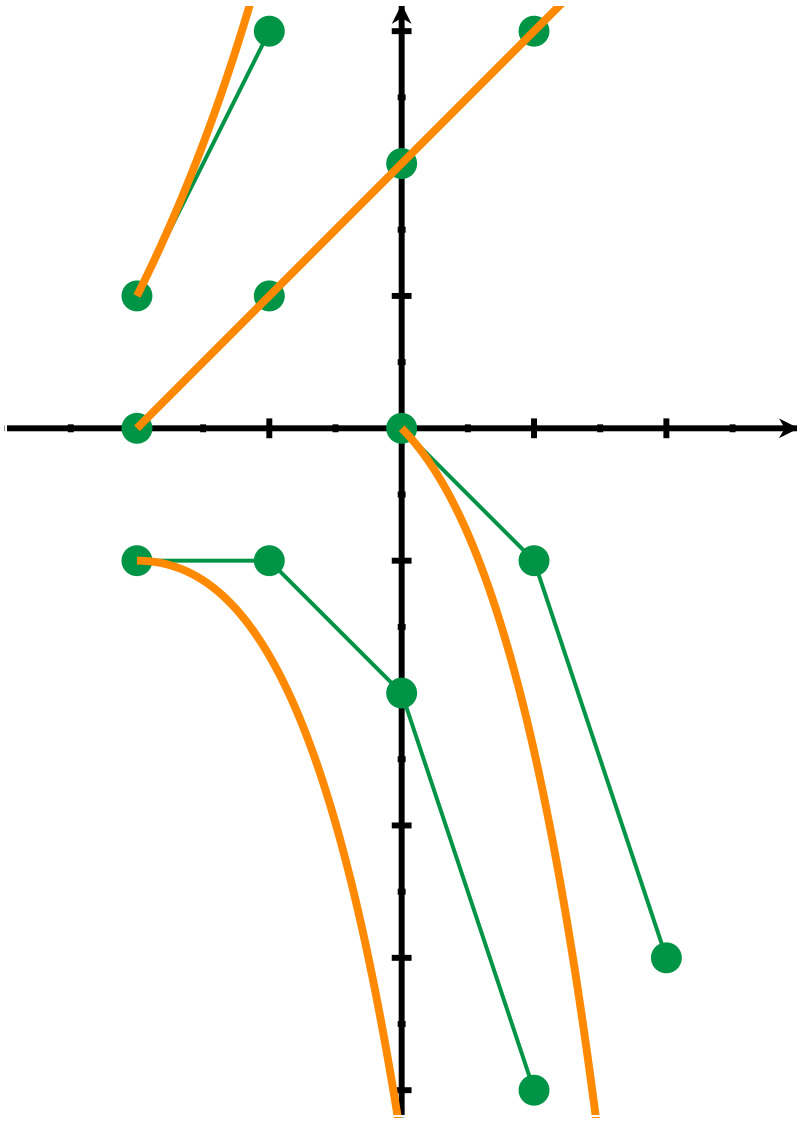

Suppose $\frac{dy}{dx} = y - x - 1$. Sketch part of the slope field for the following points:

| $x$ | $y$ | $\frac{dy}{dx}$ |
|---|---|---|
| -2 | 0 | 1 |
| -2 | 1 | 2 |
| -2 | -1 | 0 |
| -1 | 1 | 1 |
| -1 | -1 | -1 |
| 0 | 2 | 1 |
| 0 | 0 | -1 |
| 0 | -2 | -3 |
| 1 | -1 | -3 |

# Warm up

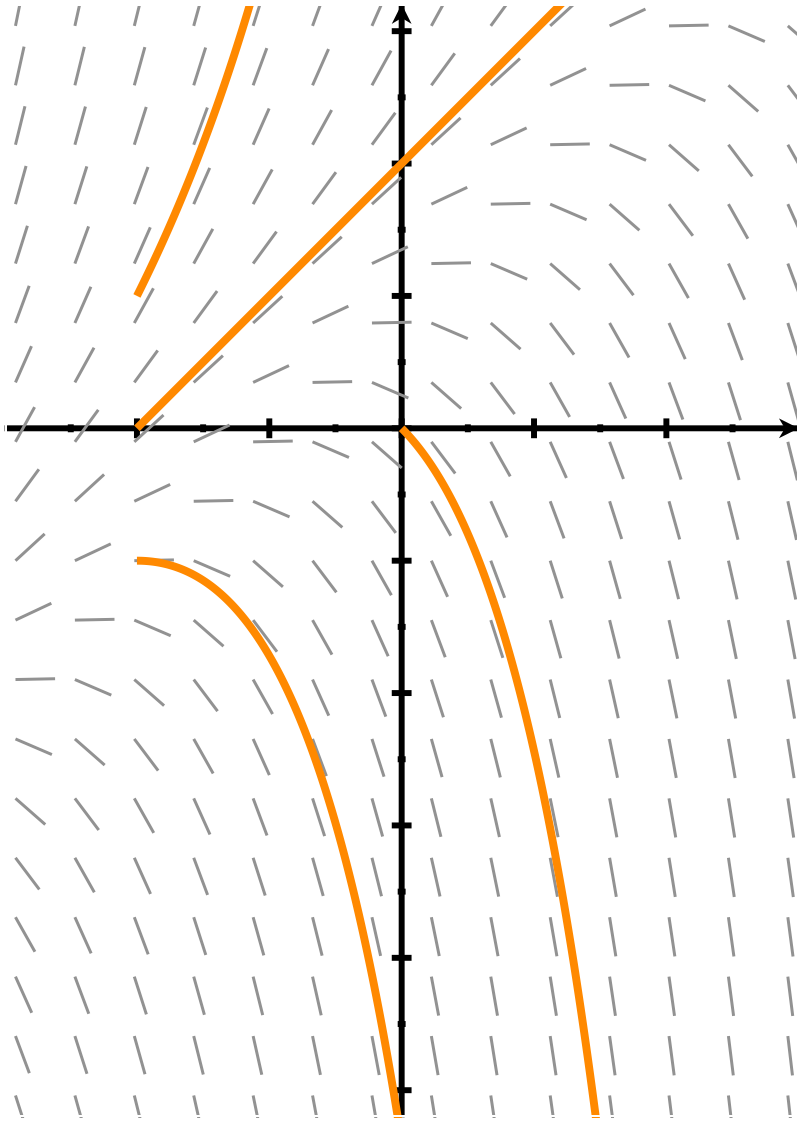

Suppose $\frac{dy}{dx} = y - x - 1$. Sketch part of the slope field for the following points:

| $x$ | $y$ | $\frac{dy}{dx}$ |
|---|---|---|
| -2 | 0 | 1 |
| -2 | 1 | 2 |
| -2 | -1 | 0 |
| -1 | 1 | 1 |
| -1 | -1 | -1 |
| 0 | 2 | 1 |
| 0 | 0 | -1 |
| 0 | -2 | -3 |
| 1 | -1 | -3 |

# Euler's Method

Assume that you have an IVP that looks like

$$\frac{dy}{dx} = F(x, y), \qquad y(x_0) = y_0$$

Pick an increment of $x$-steps, called $\Delta x$.

# Euler's Method

Assume that you have an IVP that looks like

$$\frac{dy}{dx} = F(x, y), \qquad y(x_0) = y_0$$

Pick an increment of $x$-steps, called $\Delta x$.

Start at $(x_0, y_0)$, and plot a segment with run $\Delta x$ and slope $F(x_0, y_0)$. The end is $(x_1, y_1)$. From each $(x_i, y_i)$, generate $(x_{i+1}, y_{i+1})$ by plotting a segment with run $\Delta x$ and slope $F(x_i, y_i)$.

# Euler's Method

Assume that you have an IVP that looks like

$$\frac{dy}{dx} = F(x, y), \qquad y(x_0) = y_0$$

Pick an increment of $x$-steps, called $\Delta x$.

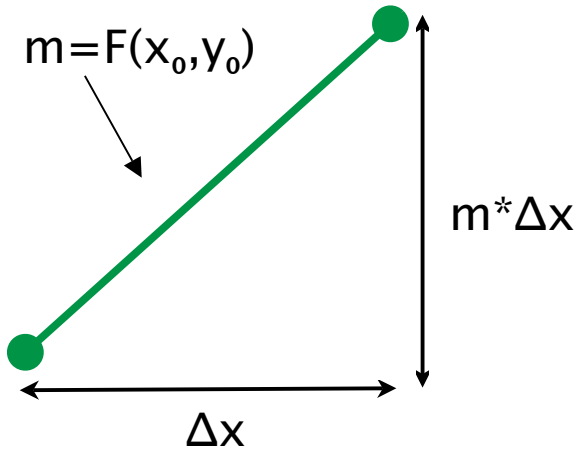

Start at $(x_0, y_0)$, and plot a segment with run $\Delta x$ and slope $F(x_0, y_0)$. The end is $(x_1, y_1)$. From each $(x_i, y_i)$, generate $(x_{i+1}, y_{i+1})$ by plotting a segment with run $\Delta x$ and slope $F(x_i, y_i)$.

$$\begin{aligned} x_{i+1} &= x_i + \Delta x \\ y_{i+1} &= y_i + \Delta x * F(x_i, y_i) \end{aligned}$$

Back to $\frac{dy}{dx} = y - x - 1 = F(x, y), \quad P_0 = (-2, -1).$

$$x_{i+1} = x_i + \Delta x$$
$$y_{i+1} = y_i + \Delta x * (y_i - x_i - 1)$$

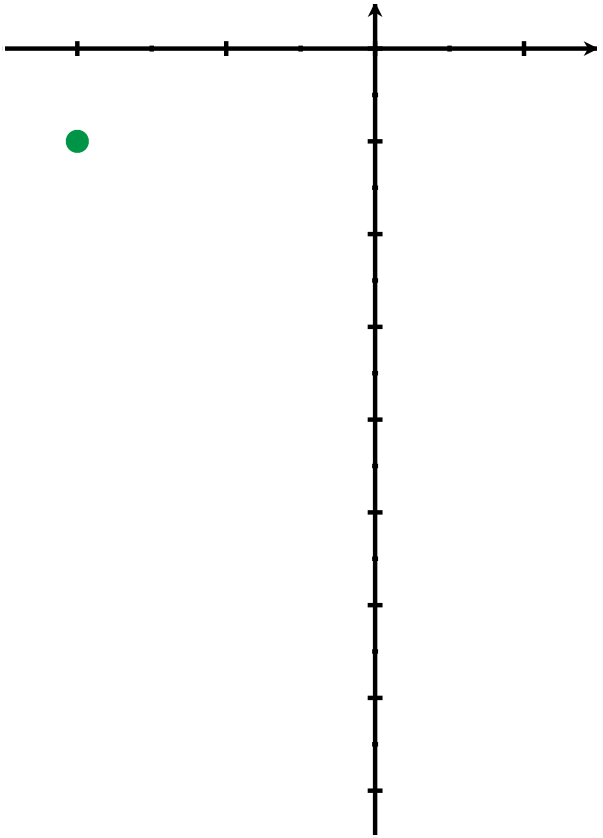

Example: $\Delta x = 1$

| $i$ | $x_i$ | $y_i$ | $F(x_i, y_i)$ | $y_{i+1}$ |
|---|---|---|---|---|
| 0 | -2 | -1 | | |
| 1 | | | | |
| 2 | | | | |
| 3 | | | | |

Back to $\frac{dy}{dx} = y - x - 1 = F(x, y), \quad P_0 = (-2, -1).$

$$x_{i+1} = x_i + \Delta x$$
$$y_{i+1} = y_i + \Delta x * (y_i - x_i - 1)$$

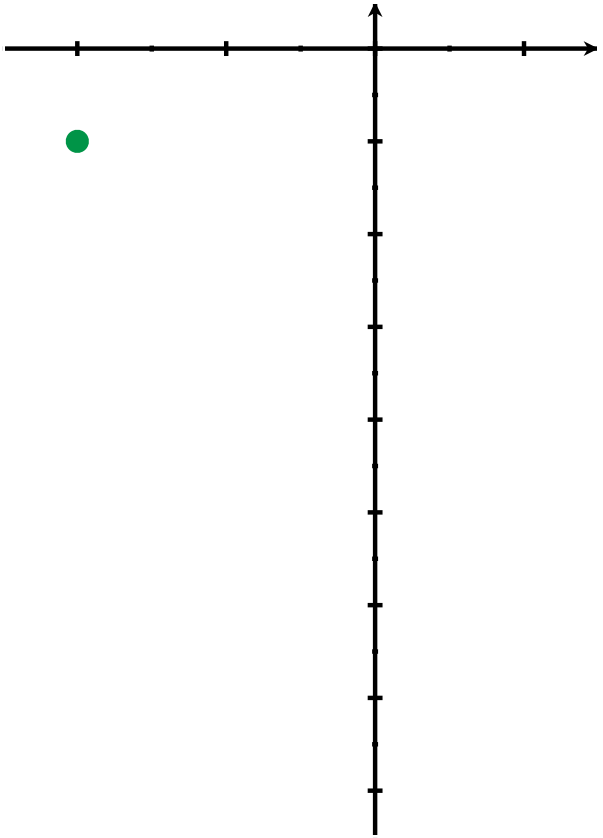

Example: $\Delta x = 1$

| $i$ | $x_i$ | $y_i$ | $F(x_i, y_i)$ | $y_{i+1}$ |
|---|---|---|---|---|
| 0 | -2 | -1 | 0 | -1+1*0 |
| 1 | | | | |
| 2 | | | | |
| 3 | | | | |

Back to $\frac{dy}{dx} = y - x - 1 = F(x, y), \quad P_0 = (-2, -1).$

$$x_{i+1} = x_i + \Delta x$$
$$y_{i+1} = y_i + \Delta x * (y_i - x_i - 1)$$

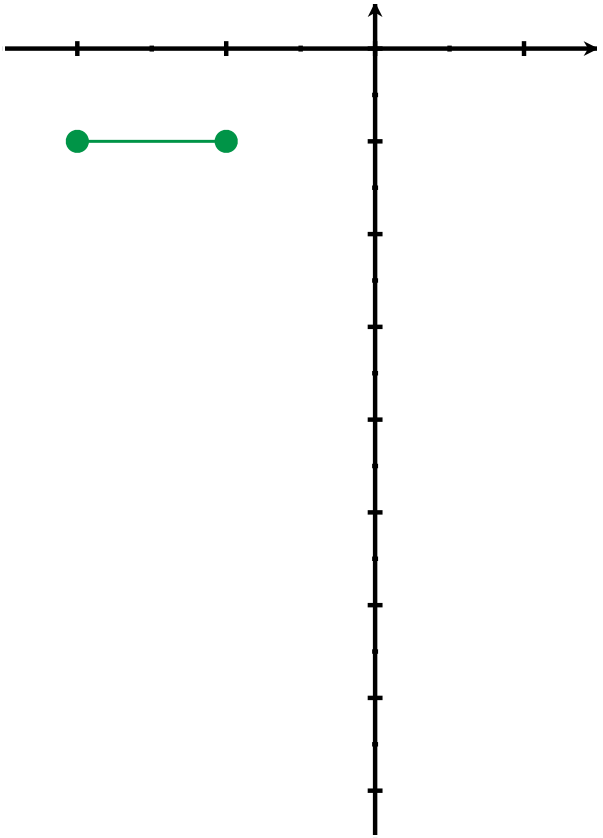

Example: $\Delta x = 1$

| $i$ | $x_i$ | $y_i$ | $F(x_i, y_i)$ | $y_{i+1}$ |
|---|---|---|---|---|
| 0 | -2 | -1 | 0 | -1+1*0 |
| 1 | -1 | -1 | | |
| 2 | | | | |
| 3 | | | | |

Back to $\frac{dy}{dx} = y - x - 1 = F(x, y), \quad P_0 = (-2, -1).$

$$x_{i+1} = x_i + \Delta x$$
$$y_{i+1} = y_i + \Delta x * (y_i - x_i - 1)$$

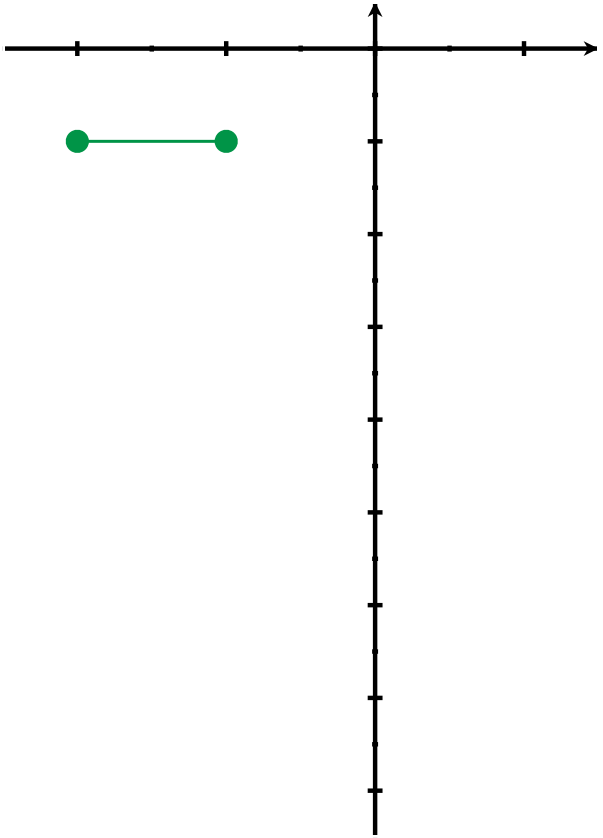

Example: $\Delta x = 1$

| $i$ | $x_i$ | $y_i$ | $F(x_i, y_i)$ | $y_{i+1}$ |
|---|---|---|---|---|
| 0 | -2 | -1 | 0 | -1+1*0 |
| 1 | -1 | -1 | -1 | -1+1*(-1) |
| 2 | | | | |
| 3 | | | | |

Back to $\frac{dy}{dx} = y - x - 1 = F(x, y), \quad P_0 = (-2, -1).$

$$x_{i+1} = x_i + \Delta x$$
$$y_{i+1} = y_i + \Delta x * (y_i - x_i - 1)$$

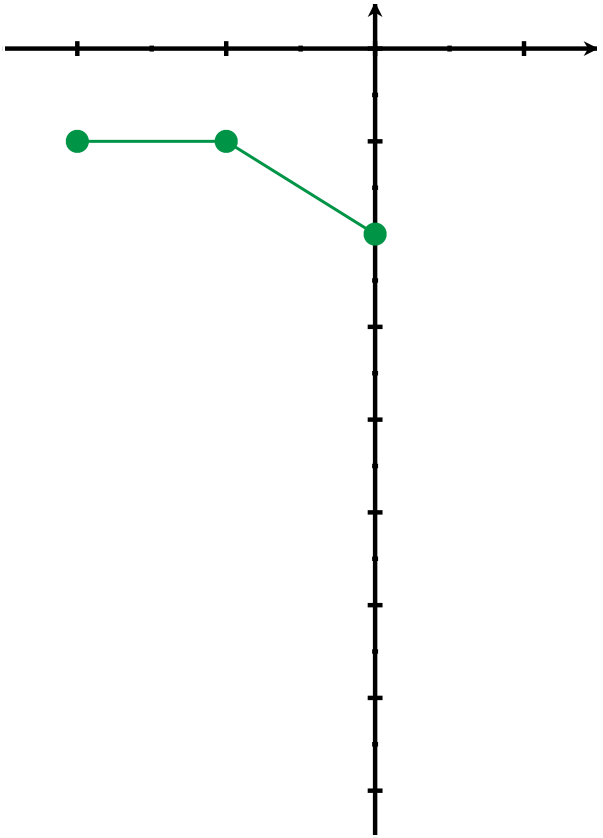

Example: $\Delta x = 1$

| $i$ | $x_i$ | $y_i$ | $F(x_i, y_i)$ | $y_{i+1}$ |
|---|---|---|---|---|
| 0 | -2 | -1 | 0 | -1+1*0 |
| 1 | -1 | -1 | -1 | -1+1*(-1) |
| 2 | 0 | -2 | | |
| 3 | | | | |

Back to $\frac{dy}{dx} = y - x - 1 = F(x, y), \quad P_0 = (-2, -1).$

$$x_{i+1} = x_i + \Delta x$$
$$y_{i+1} = y_i + \Delta x * (y_i - x_i - 1)$$

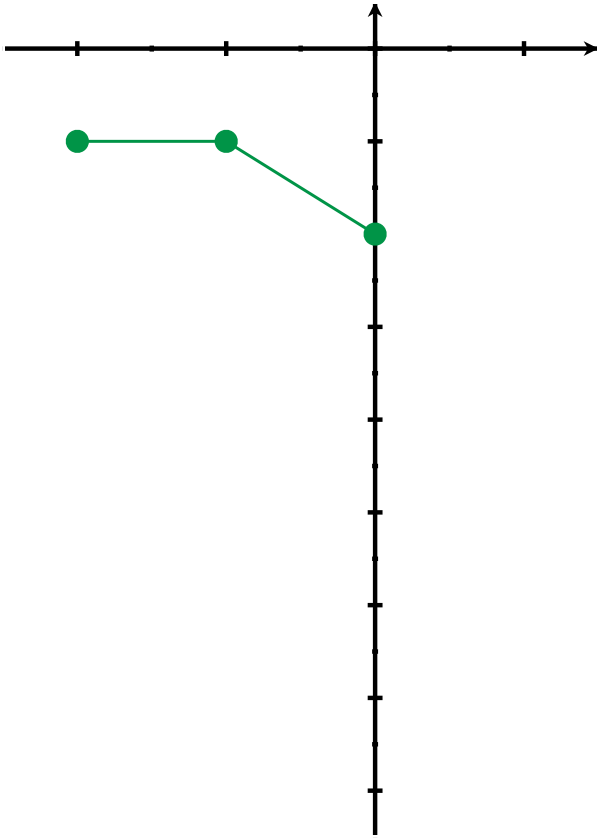

Example: $\Delta x = 1$

| $i$ | $x_i$ | $y_i$ | $F(x_i, y_i)$ | $y_{i+1}$ |
|---|---|---|---|---|
| 0 | -2 | -1 | 0 | -1+1*0 |
| 1 | -1 | -1 | -1 | -1+1*(-1) |
| 2 | 0 | -2 | -3 | -2+1*(-3) |
| 3 | | | | |

Back to $\frac{dy}{dx} = y - x - 1 = F(x, y), \quad P_0 = (-2, -1).$

$$x_{i+1} = x_i + \Delta x$$
$$y_{i+1} = y_i + \Delta x * (y_i - x_i - 1)$$

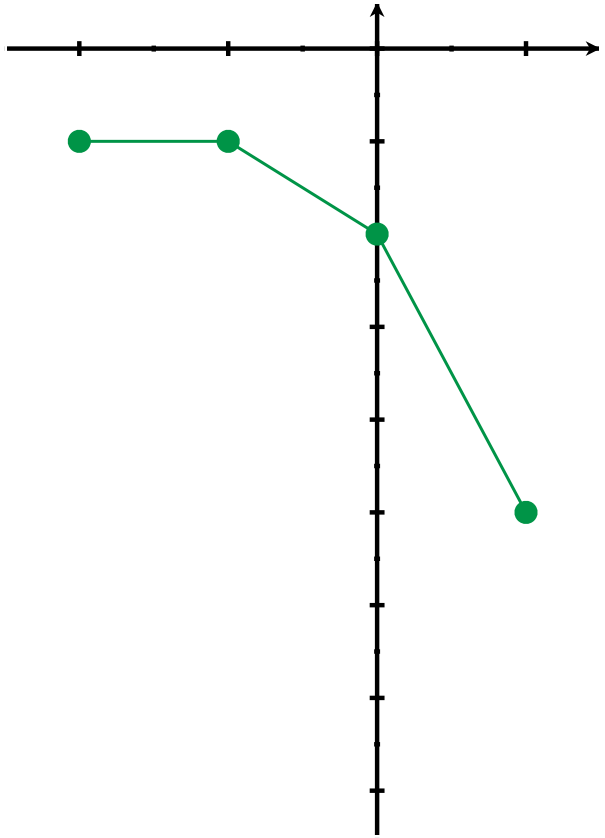

Example: $\Delta x = 1$

| $i$ | $x_i$ | $y_i$ | $F(x_i, y_i)$ | $y_{i+1}$ |
|---|---|---|---|---|
| 0 | -2 | -1 | 0 | -1+1*0 |
| 1 | -1 | -1 | -1 | -1+1*(-1) |
| 2 | 0 | -2 | -3 | -2+1*(-3) |
| 3 | 1 | -5 | | |

$\Delta x = 1, y_3 = -5$

Back to $\frac{dy}{dx} = y - x - 1 = F(x, y), \quad P_0 = (-2, -1).$

$$x_{i+1} = x_i + \Delta x$$
$$y_{i+1} = y_i + \Delta x * (y_i - x_i - 1)$$

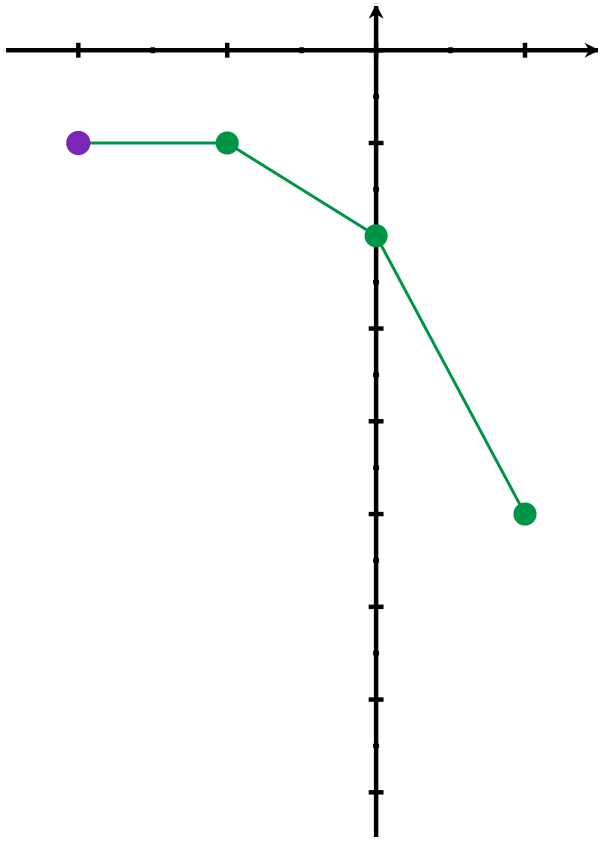

Example: $\Delta x = 1/2$

| $i$ | $x_i$ | $y_i$ | $F(x_i, y_i)$ | $y_{i+1}$ |
|---|---|---|---|---|
| 0 | -2 | -1 | | |
| 1 | | | | |
| 2 | | | | |
| 3 | | | | |

$\Delta x = 1, y_3 = -5$

Back to $\frac{dy}{dx} = y - x - 1 = F(x, y), \quad P_0 = (-2, -1).$

$$x_{i+1} = x_i + \Delta x$$
$$y_{i+1} = y_i + \Delta x * (y_i - x_i - 1)$$

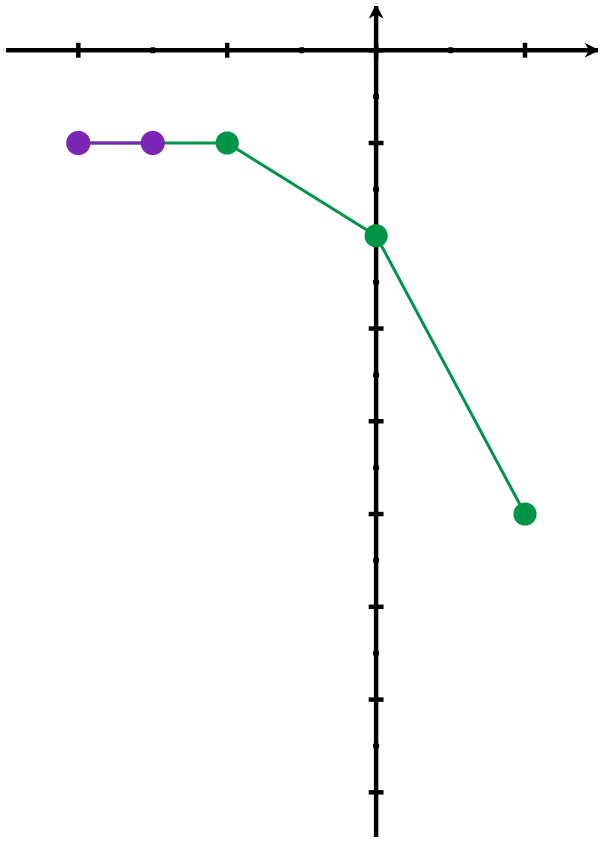

Example: $\Delta x = 1/2$

| $i$ | $x_i$ | $y_i$ | $F(x_i, y_i)$ | $y_{i+1}$ |
|---|---|---|---|---|
| 0 | -2 | -1 | 0 | $-1+\frac{1}{2}*0$ |
| 1 | $-\frac{3}{2}$ | -1 | | |
| 2 | | | | |
| 3 | | | | |

$\Delta x = 1, y_3 = -5$

Back to $\frac{dy}{dx} = y - x - 1 = F(x, y), \quad P_0 = (-2, -1).$

$$x_{i+1} = x_i + \Delta x$$
$$y_{i+1} = y_i + \Delta x * (y_i - x_i - 1)$$

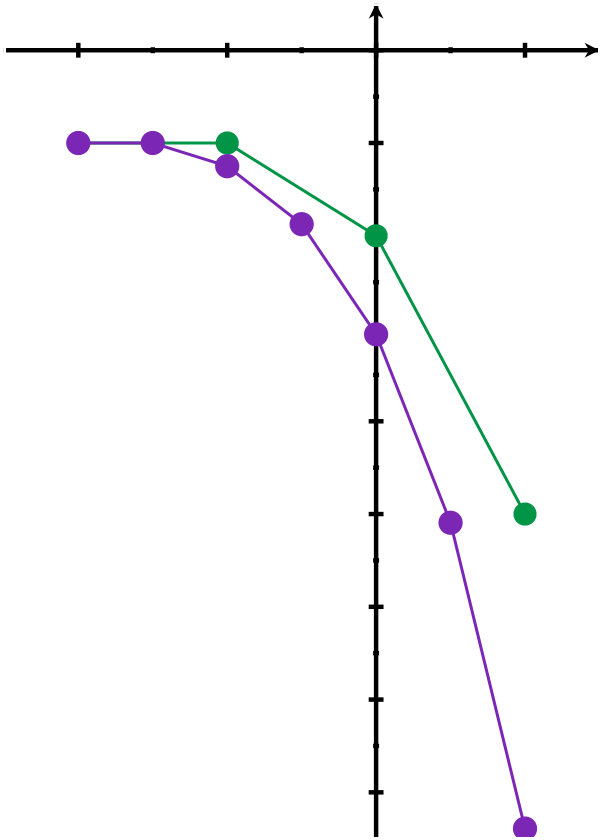

Example: $\Delta x = 1/2$

| $i$ | $x_i$ | $y_i$ | $F(x_i, y_i)$ | $y_{i+1}$ |
|---|---|---|---|---|
| 0 | -2 | -1 | 0 | $-1+\frac{1}{2}*0$ |
| 1 | $-\frac{3}{2}$ | -1 | $-\frac{1}{2}$ | $-1+\frac{1}{2}*(-\frac{1}{2})$ |
| 2 | -1 | $-\frac{5}{4}$ | $-\frac{5}{4}$ | $-\frac{5}{4}+\frac{1}{2}*(-\frac{5}{4})$ |
| 3 | $-\frac{1}{2}$ | $-\frac{15}{8}$ | $-\frac{19}{8}$ | $-\frac{15}{8}+\frac{1}{2}*(-\frac{19}{8})$ |
| 4 | 0 | -3.0625 | -4.0625 | |
| 5 | $\frac{1}{2}$ | -5.0938 | -6.5938 | |
| 6 | 1 | $-8.3906 = y_6$ | | |

$\Delta x = 1, y_3 = -5$

Back to $\frac{dy}{dx} = y - x - 1 = F(x, y), \quad P_0 = (-2, -1).$

$$x_{i+1} = x_i + \Delta x$$
$$y_{i+1} = y_i + \Delta x * (y_i - x_i - 1)$$

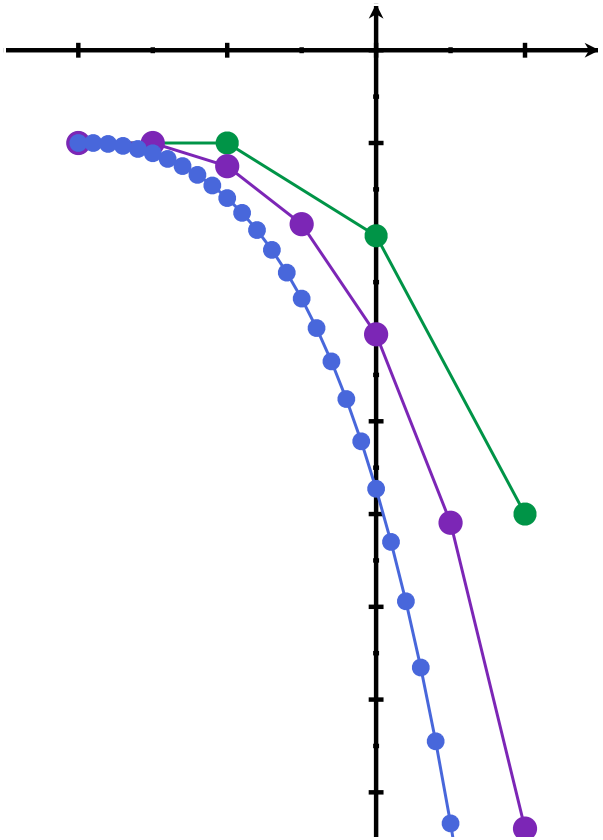

Example: $\Delta x = 1/2$

| $i$ | $x_i$ | $y_i$ | $F(x_i, y_i)$ | $y_{i+1}$ |
|---|---|---|---|---|
| 0 | -2 | -1 | 0 | $-1+\frac{1}{2}*0$ |
| 1 | $-\frac{3}{2}$ | -1 | $-\frac{1}{2}$ | $-1+\frac{1}{2}*(-\frac{1}{2})$ |
| 2 | -1 | $-\frac{5}{4}$ | $-\frac{5}{4}$ | $-\frac{5}{4}+\frac{1}{2}*(-\frac{5}{4})$ |
| 3 | $-\frac{1}{2}$ | $-\frac{15}{8}$ | $-\frac{19}{8}$ | $-\frac{15}{8}+\frac{1}{2}*(-\frac{19}{8})$ |
| 4 | 0 | -3.0625 | -4.0625 | |
| 5 | $\frac{1}{2}$ | -5.0938 | -6.5938 | |
| 6 | 1 | $-8.3906 = y_6$ | | |

$\Delta x = 1, y_3 = -5$

$\Delta x = .1, y_{30} = -14.449$

Back to $\frac{dy}{dx} = y - x - 1 = F(x, y), \quad P_0 = (-2, -1).$

$$x_{i+1} = x_i + \Delta x$$
$$y_{i+1} = y_i + \Delta x * (y_i - x_i - 1)$$

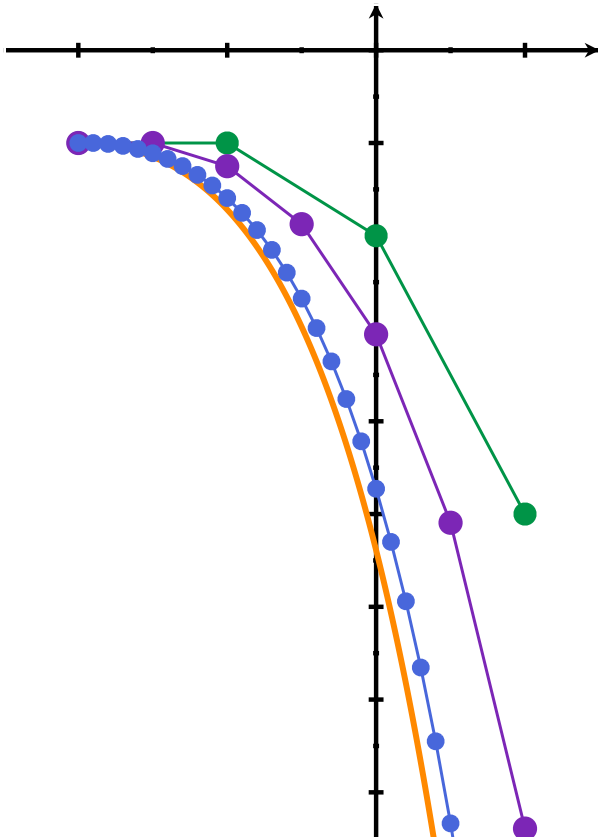

Example: $\Delta x = 1/2$

| $i$ | $x_i$ | $y_i$ | $F(x_i, y_i)$ | $y_{i+1}$ |
|---|---|---|---|---|
| 0 | -2 | -1 | 0 | $-1+\frac{1}{2}*0$ |
| 1 | $-\frac{3}{2}$ | -1 | $-\frac{1}{2}$ | $-1+\frac{1}{2}*(-\frac{1}{2})$ |
| 2 | -1 | $-\frac{5}{4}$ | $-\frac{5}{4}$ | $-\frac{5}{4}+\frac{1}{2}*(-\frac{5}{4})$ |
| 3 | $-\frac{1}{2}$ | $-\frac{15}{8}$ | $-\frac{19}{8}$ | $-\frac{15}{8}+\frac{1}{2}*(-\frac{19}{8})$ |
| 4 | 0 | -3.0625 | -4.0625 | |
| 5 | $\frac{1}{2}$ | -5.0938 | -6.5938 | |
| 6 | 1 | $-8.3906 = y_6$ | | |

$\Delta x = 1, y_3 = -5$

$\Delta x = .1, y_{30} = -14.449$

Actual solution: $y = -e^{x+2} + x + 2,$ $\quad y(1) \approx -17.0855$

Spreadsheet set up:

| in cell... | A1 | B1 | C1 | D1 | A2 | B2 | C2 | F2 |
|---|---|---|---|---|---|---|---|---|
| put... | i | xi | yi | mi | 0 | $x_0$ | $y_0$ | $\Delta x$ |

(In the last example, $x_0$ was -2 and $y_0$ was -1 and $\Delta x$ was 1, $\frac{1}{2}$,...)

| in cell... | D2 | B3 | C3 |
|---|---|---|---|
| put... | $=F(B2, C2)$ | =B2+$F$2 | =C2+$F$2*D2 |
| | | $x_{i+1} = x_i + \Delta x$ | $y_{i+1} = y_i + \Delta x * m_i$ |

(In the last example, $F(B2, C2)$ was C2−B2−1)

# Another example

If $\dfrac{dy}{dx} = \dfrac{y^2 + 3y}{x + 4}$ and $y(0) = -1$, what is $y(3)$?

# Another example

If $\dfrac{dy}{dx} = \dfrac{y^2 + 3y}{x + 4}$ and $y(0) = -1$, what is $y(3)$?

**Can I just solve?** Separate...

$$\int \frac{1}{y^2 + 3y} dy = \int \frac{1}{x + 4} dx$$

# Another example

If $\dfrac{dy}{dx} = \dfrac{y^2 + 3y}{x + 4}$ and $y(0) = -1$, what is $y(3)$?

**Can I just solve?** Separate...

$$\textbf{???} = \int \frac{1}{y^2 + 3y} dy = \int \frac{1}{x + 4} dx = \ln|x + 4| + C$$

# Another example

If $\dfrac{dy}{dx} = \dfrac{y^2 + 3y}{x + 4}$ and $y(0) = -1$, what is $y(3)$?

**Can I just solve?** Separate...

$$\textbf{???} = \int \frac{1}{y^2 + 3y} dy = \int \frac{1}{x + 4} dx = \ln|x + 4| + C$$

**Estimate!** Try $\Delta x = 1$

# Another example

If $\dfrac{dy}{dx} = \dfrac{y^2 + 3y}{x + 4}$ and $y(0) = -1$, what is $y(3)$?

**Can I just solve?** Separate...

$$\textbf{???} = \int \frac{1}{y^2 + 3y} dy = \int \frac{1}{x + 4} dx = \ln|x + 4| + C$$

**Estimate!** Try $\Delta x = 1$
$x_0 = 1$, $y_0 = -1$

$m_0 =$ $\qquad$ $x_1 =$ $\qquad$ $y_1 =$

$m_1 =$ $\qquad$ $x_2 =$ $\qquad$ $y_2 =$

$m_2 =$ $\qquad$ $x_3 =$

$y_3 =$

# Another example

If $\dfrac{dy}{dx} = \dfrac{y^2 + 3y}{x + 4}$ and $y(0) = -1$, what is $y(3)$?

**Can I just solve?** Separate...

$$\textbf{???} = \int \frac{1}{y^2 + 3y} dy = \int \frac{1}{x + 4} dx = \ln|x + 4| + C$$

**Estimate!** Try $\Delta x = 1$
$x_0 = 1$, $y_0 = -1$

$m_0 = \frac{(-1)^2 + 3(-1)}{0+4} = -0.5$ $\quad x_1 =$ $\quad y_1 =$

$m_1 =$ $\quad x_2 =$ $\quad y_2 =$

$m_2 =$ $\quad x_3 =$

$y_3 =$

# Another example

If $\dfrac{dy}{dx} = \dfrac{y^2 + 3y}{x + 4}$ and $y(0) = -1$, what is $y(3)$?

**Can I just solve?** Separate...

$$\textbf{???} = \int \frac{1}{y^2 + 3y} dy = \int \frac{1}{x + 4} dx = \ln|x + 4| + C$$

**Estimate!** Try $\Delta x = 1$
$x_0 = 1$, $y_0 = -1$

$m_0 = \frac{(-1)^2 + 3(-1)}{0+4} = -0.5$ $\quad x_1 = 0 + 1 = 1 \quad y_1 = -1 + 1 * (-0.5) = -1.5$

$m_1 =$ $\quad x_2 =$ $\quad y_2 =$

$m_2 =$ $\quad x_3 =$

$y_3 =$

# Another example

If $\dfrac{dy}{dx} = \dfrac{y^2 + 3y}{x + 4}$ and $y(0) = -1$, what is $y(3)$?

**Can I just solve?** Separate...

$$\textbf{???} = \int \frac{1}{y^2 + 3y} dy = \int \frac{1}{x + 4} dx = \ln|x + 4| + C$$

**Estimate!** Try $\Delta x = 1$
$x_0 = 1$, $y_0 = -1$

$m_0 = \frac{(-1)^2 + 3(-1)}{0+4} = -0.5$ $\quad x_1 = 0 + 1 = 1 \quad y_1 = -1 + 1 * (-0.5) = -1.5$

$m_1 = \frac{(-1.5)^2 + 3(-1.5)}{1+4} = -0.45$ $\quad x_2 = \quad y_2 =$

$m_2 =$ $\quad x_3 =$

$y_3 =$

# Another example

If $\dfrac{dy}{dx} = \dfrac{y^2 + 3y}{x + 4}$ and $y(0) = -1$, what is $y(3)$?

**Can I just solve?** Separate...

$$\textbf{???} = \int \frac{1}{y^2 + 3y} dy = \int \frac{1}{x + 4} dx = \ln|x + 4| + C$$

**Estimate!** Try $\Delta x = 1$
$x_0 = 1$, $y_0 = -1$

$m_0 = \frac{(-1)^2 + 3(-1)}{0+4} = -0.5$ $\quad$ $x_1 = 0 + 1 = 1$ $\quad$ $y_1 = -1 + 1 * (-0.5) = -1.5$

$m_1 = \frac{(-1.5)^2 + 3(-1.5)}{1+4} = -0.45$ $\quad$ $x_2 = 1 + 1 = 2$ $\quad$ $y_2 = -1.5 + 1 * (-0.45) = -1.95$

$m_2 =$ $\quad$ $x_3 =$

$y_3 =$

# Another example

If $\dfrac{dy}{dx} = \dfrac{y^2 + 3y}{x + 4}$ and $y(0) = -1$, what is $y(3)$?

**Can I just solve?** Separate...

$$\textbf{???} = \int \frac{1}{y^2 + 3y} dy = \int \frac{1}{x + 4} dx = \ln|x + 4| + C$$

**Estimate!** Try $\Delta x = 1$
$x_0 = 1$, $y_0 = -1$

$m_0 = \frac{(-1)^2 + 3(-1)}{0+4} = -0.5$ $\quad x_1 = 0 + 1 = 1 \quad y_1 = -1 + 1 * (-0.5) = -1.5$

$m_1 = \frac{(-1.5)^2 + 3(-1.5)}{1+4} = -0.45$ $\quad x_2 = 1 + 1 = 2 \quad y_2 = -1.5 + 1 * (-0.45) = -1.95$

$m_2 = \frac{(-1.95)^2 + 3(-1.95)}{2+4} = -0.34125$ $\quad x_3 =$

$y_3 =$

# Another example

If $\dfrac{dy}{dx} = \dfrac{y^2 + 3y}{x + 4}$ and $y(0) = -1$, what is $y(3)$?

**Can I just solve?** Separate...

$$\textbf{???} = \int \frac{1}{y^2 + 3y} dy = \int \frac{1}{x + 4} dx = \ln|x + 4| + C$$

**Estimate!** Try $\Delta x = 1$
$x_0 = 1$, $y_0 = -1$

$m_0 = \frac{(-1)^2 + 3(-1)}{0+4} = -0.5$ $\quad x_1 = 0 + 1 = 1 \quad y_1 = -1 + 1 * (-0.5) = -1.5$

$m_1 = \frac{(-1.5)^2 + 3(-1.5)}{1+4} = -0.45$ $\quad x_2 = 1 + 1 = 2 \quad y_2 = -1.5 + 1 * (-0.45) = -1.95$

$m_2 = \frac{(-1.95)^2 + 3(-1.95)}{2+4} = -0.34125$ $\quad x_3 = 2 + 1 = 3$

$y_3 = -1.95 + 1 * (-0.34125) = \boxed{-2.29125}$

| i | xi | yi | mi |
|---|---|---|---|
| 0 | 0 | -1 | -0.5 |
| 1 | 1 | -1.5 | -0.45 |
| 2 | 2 | -1.95 | -0.34125 |
| 3 | 3 | -2.29125 | |

| Dx |
|---|
| 1 |

| i | xi | yi | mi |
|---|---|---|---|
| 0 | 0 | -1 | -0.5 |
| 1 | 0.5 | -1.25 | -0.486111111 |
| 2 | 1 | -1.493055556 | -0.449990355 |
| 3 | 1.5 | -1.718050733 | -0.40044616 |
| 4 | 2 | -1.918273813 | -0.34584117 |
| 5 | 2.5 | -2.091194398 | -0.292382951 |
| 6 | 3 | -2.237385873 | |

| Dx |
|---|
| 0.5 |

| i | xi | yi | mi |
|---|---|---|---|
| 0 | 0 | -1 | -0.5 |
| 1 | 0.1 | -1.05 | -0.499390244 |
| 2 | 0.2 | -1.099939024 | -0.497607432 |
| 3 | 0.3 | -1.149699768 | -0.494718546 |
| 4 | 0.4 | -1.199171622 | -0.490795974 |
| 5 | 0.5 | -1.24825122 | -0.485916123 |
| 6 | 0.6 | -1.296842832 | -0.480158079 |
| 7 | 0.7 | -1.34485864 | -0.473602374 |
| 8 | 0.8 | -1.392218877 | -0.466329839 |
| 9 | 0.9 | -1.438851861 | -0.458420593 |
| 10 | 1 | -1.48469392 | -0.449953145 |
| 11 | 1.1 | -1.529689235 | -0.441003637 |
| 12 | 1.2 | -1.573789599 | -0.431645211 |
| 13 | 1.3 | -1.61695412 | -0.421947497 |
| 14 | 1.4 | -1.659148869 | -0.411976229 |
| 15 | 1.5 | -1.700346492 | -0.401792961 |
| 16 | 1.6 | -1.740525788 | -0.391454883 |
| 17 | 1.7 | -1.779671277 | -0.381014733 |
| 18 | 1.8 | -1.81777275 | -0.370520772 |
| 19 | 1.9 | -1.854824827 | -0.360016838 |
| 20 | 2 | -1.890826511 | -0.34954244 |
| 21 | 2.1 | -1.925780755 | -0.33913291 |
| 22 | 2.2 | -1.959694046 | -0.328819578 |
| 23 | 2.3 | -1.992576004 | -0.318629981 |
| 24 | 2.4 | -2.024439002 | -0.308588083 |
| 25 | 2.5 | -2.05529781 | -0.298714514 |
| 26 | 2.6 | -2.085169262 | -0.289026808 |
| 27 | 2.7 | -2.114071942 | -0.279539649 |
| 28 | 2.8 | -2.142025907 | -0.270265108 |
| 29 | 2.9 | -2.169052418 | -0.261212879 |
| 30 | 3 | -2.195173706 | |

Dx
0.1

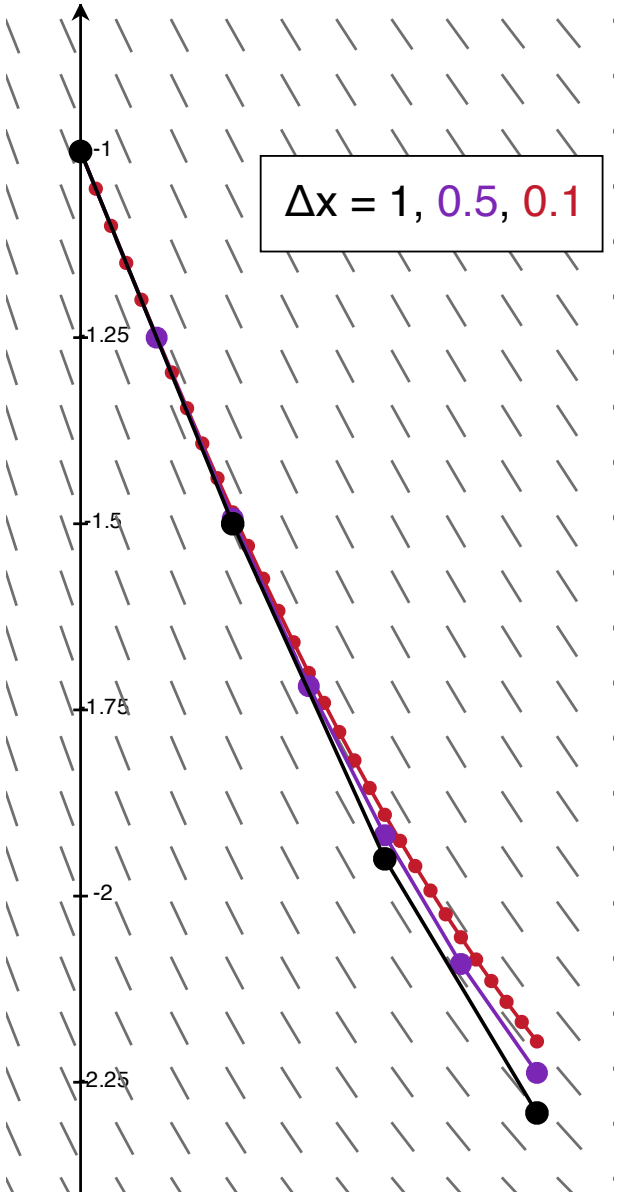